



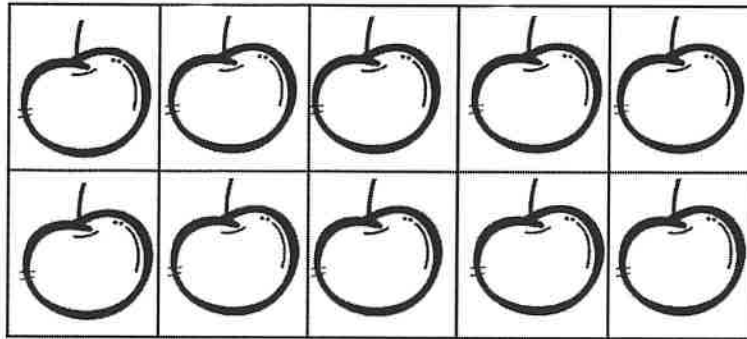


Name: _____

Addition


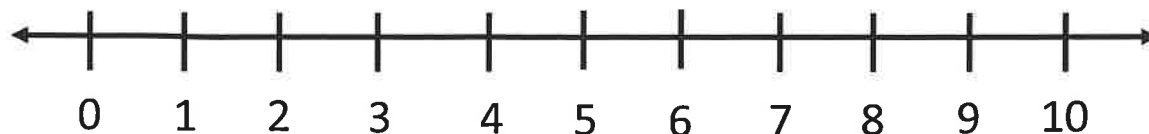


Add the numbers to find the sum. Color the cherries.



Name _____ Date _____

Addition



Andy likes to catch frogs. He caught six little frogs and three big frogs. How many frogs did he catch in all?


Ten Frame				

Equation	Sum
_____ + _____ = _____	



Lunch Boxes

Name _____



The Beginning:

There are 3 lunch boxes in the hall.

The Middle:

There is 1 lunch box in the classroom.

The End:

There are _____ lunch boxes altogether.

My math equation:

$$\square + \square = \square$$

©Nancy Wilcox Richards

